Determine which letter best answer the question.

1) Which 10 × 1 grid is shaded to represent the decimal number that, when added to 0.2, results in a total of 1.00?

A 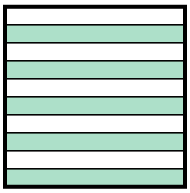 B 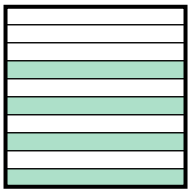 C 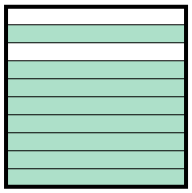 D 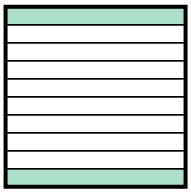

2) Which 10 × 10 grid is shaded to represent the decimal number that, when added to 0.27, results in a total of 1.00?

A 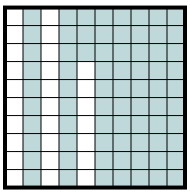 B 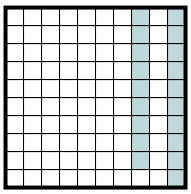 C 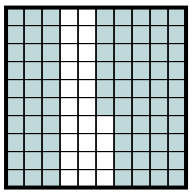 D 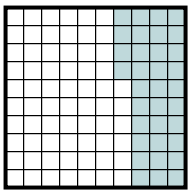

3) Which 10 × 10 grid is shaded to represent the decimal number that, when added to 0.06, results in a total of 1.00?

A 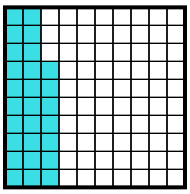 B 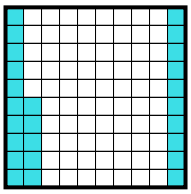 C 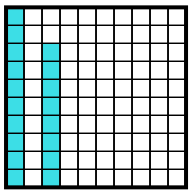 D 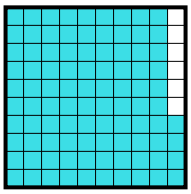

4) Which 10 × 1 grid is shaded to represent the decimal number that, when added to 0.6, results in a total of 1.00?

A 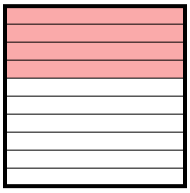 B 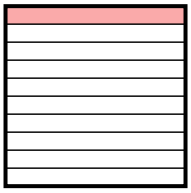 C 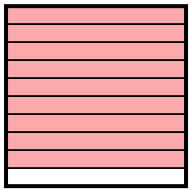 D 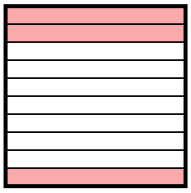

5) Which 10 × 10 grid is shaded to represent the decimal number that, when added to 0.95, results in a total of 1.00?

A 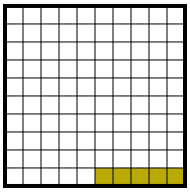 B 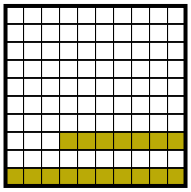 C 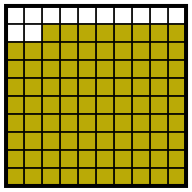 D 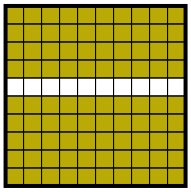

6) Which 10 × 10 grid is shaded to represent the decimal number that, when added to 0.89, results in a total of 1.00?

A 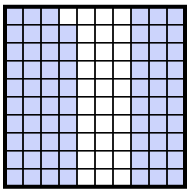 B 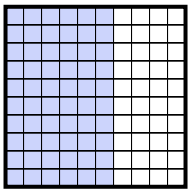 C 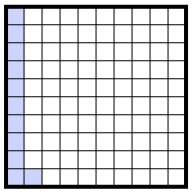 D 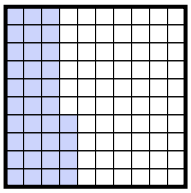

Answers

1. _____
2. _____
3. _____
4. _____
5. _____
6. _____

1-6	83	67	50	33	17	0

Name: **Answer Key**

Determine which letter best answer the question.

1) Which 10 × 1 grid is shaded to represent the decimal number that, when added to 0.2, results in a total of 1.00?

A 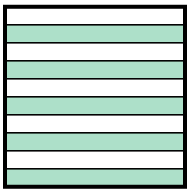
B 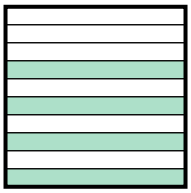
C 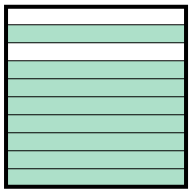
D 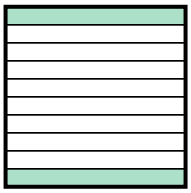

2) Which 10 × 10 grid is shaded to represent the decimal number that, when added to 0.27, results in a total of 1.00?

A 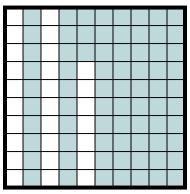
B 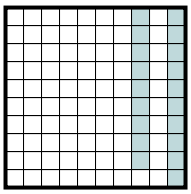
C 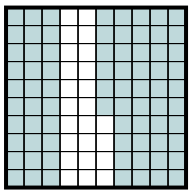
D 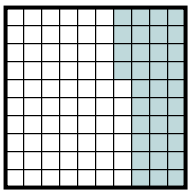

3) Which 10 × 10 grid is shaded to represent the decimal number that, when added to 0.06, results in a total of 1.00?

A 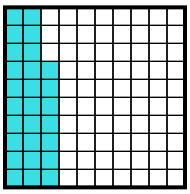
B 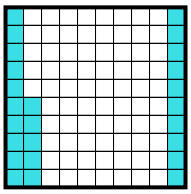
C 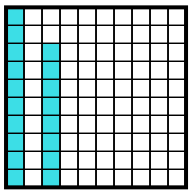
D 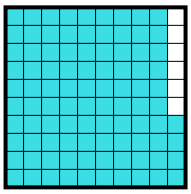

4) Which 10 × 1 grid is shaded to represent the decimal number that, when added to 0.6, results in a total of 1.00?

A 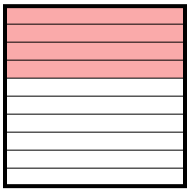
B 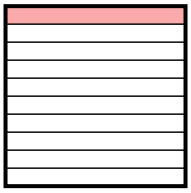
C 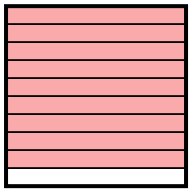
D 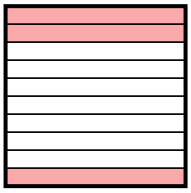

5) Which 10 × 10 grid is shaded to represent the decimal number that, when added to 0.95, results in a total of 1.00?

A 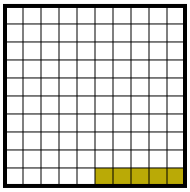
B 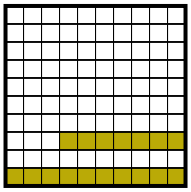
C 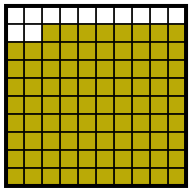
D 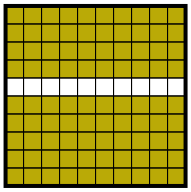

6) Which 10 × 10 grid is shaded to represent the decimal number that, when added to 0.89, results in a total of 1.00?

A 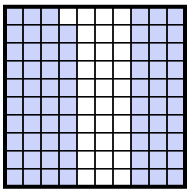
B 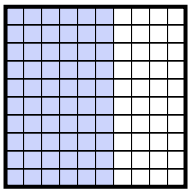
C 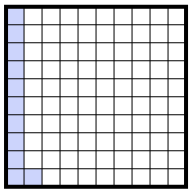
D 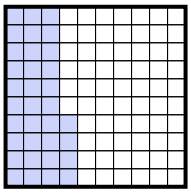

Answers

1. C
2. A
3. D
4. A
5. A
6. C

1-6	83	67	50	33	17	0